NAME | DATE

Drawing Shapes

1 Draw a shape with 5 sides and one right angle.

2 Draw a shape with only two parallel sides.

3 Draw a shape with 2 acute angles.

4 Draw a shape with only obtuse angles.

5 Draw a quadrilateral with 2 parallel sides.

6 Draw a quadrilateral with 4 congruent sides.

©2013 THE MATH LEARNING CENTER PREPUB PREVIEW